Datum: …./…./….

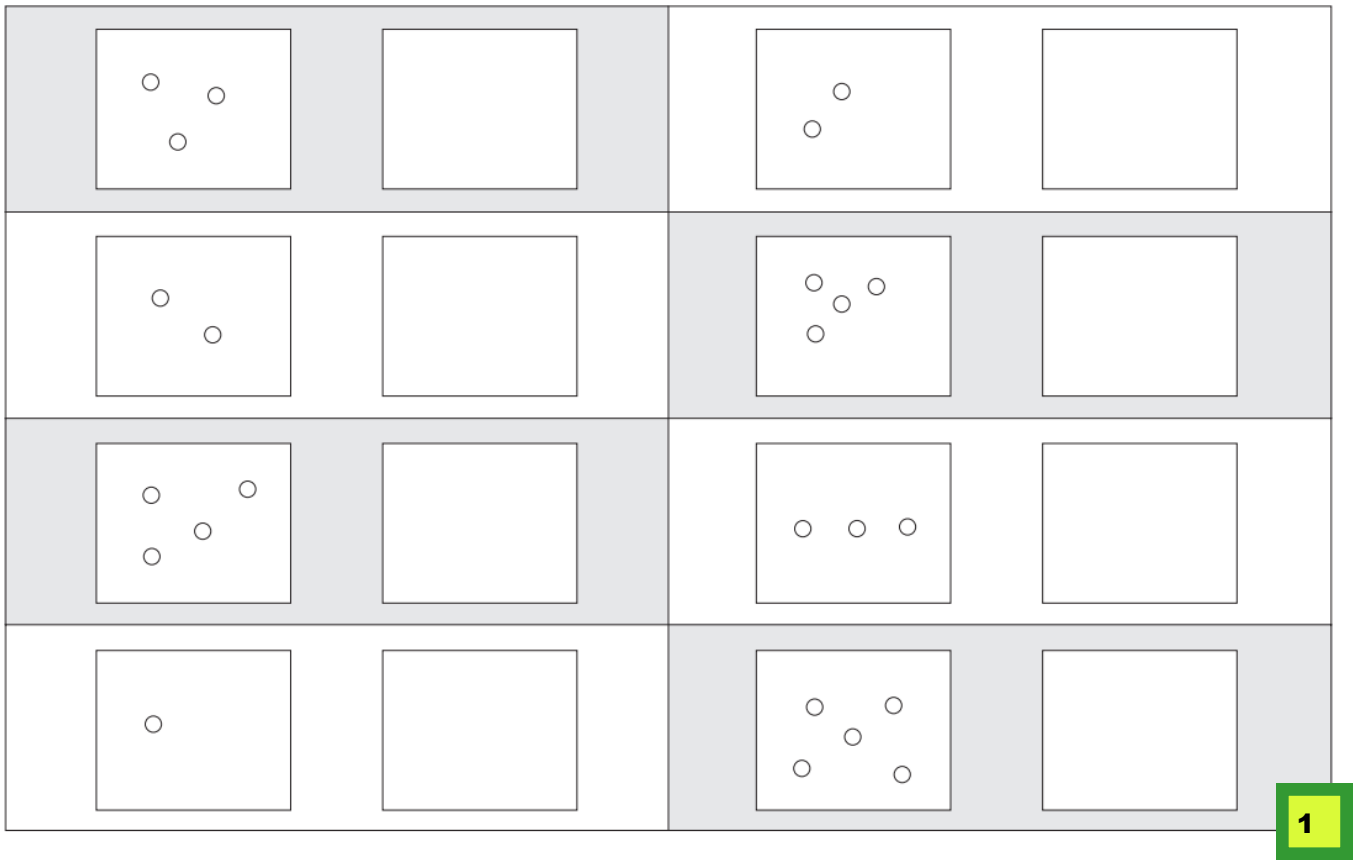

Teken zo dat er 1 stip MEER staat | **Teken zo dat er 1 stip MINDER staat**

Datum: …./…./….

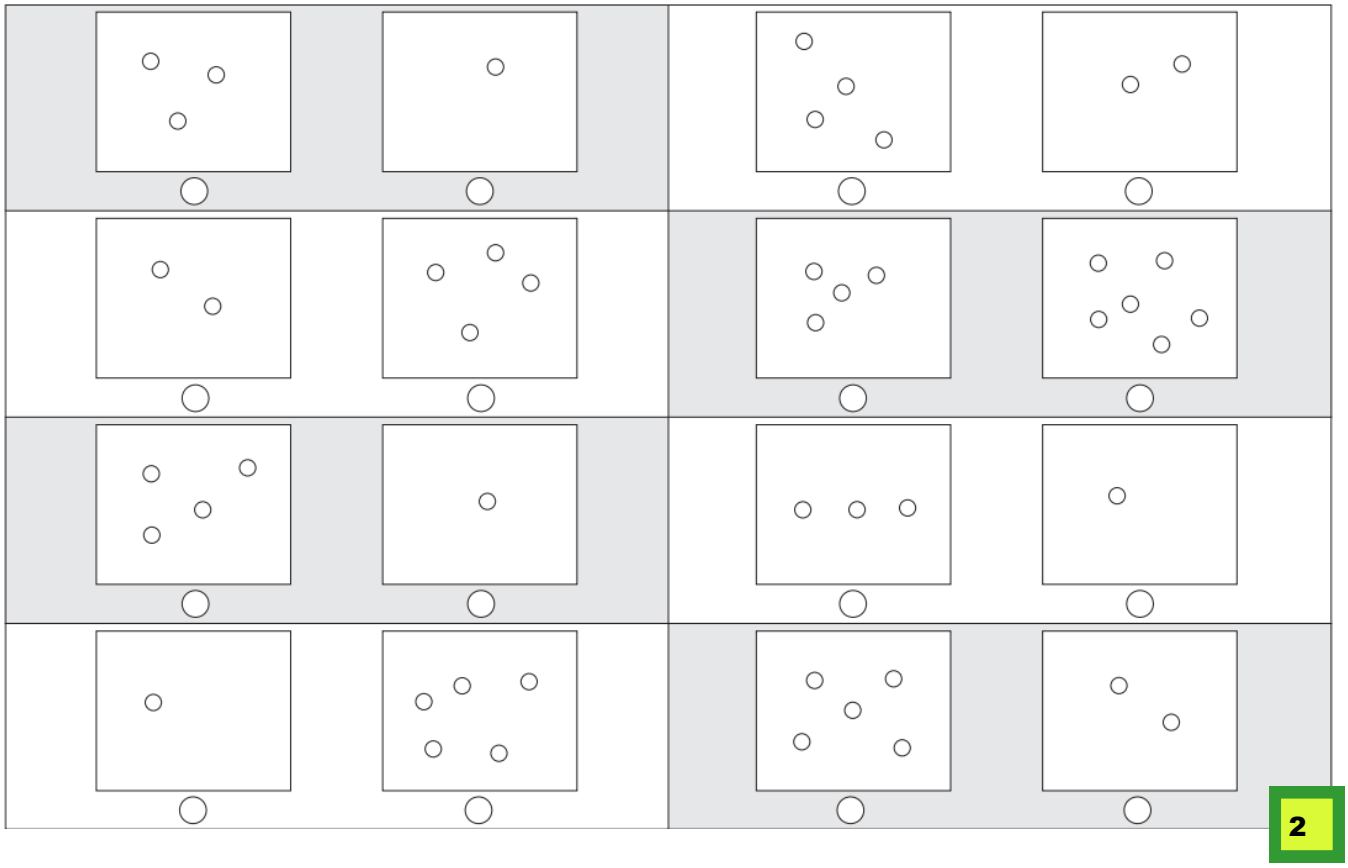

Kleur de bol waar het MINSTE stippen staan | **Kleur de bol waar het MEESTE stippen staan**